SATISH CHANDRA MEMORIAL SCHOOL

NAME-

CLASS - SEC - ROLL -

SUB- MATHS (WORKSHEET)

1.

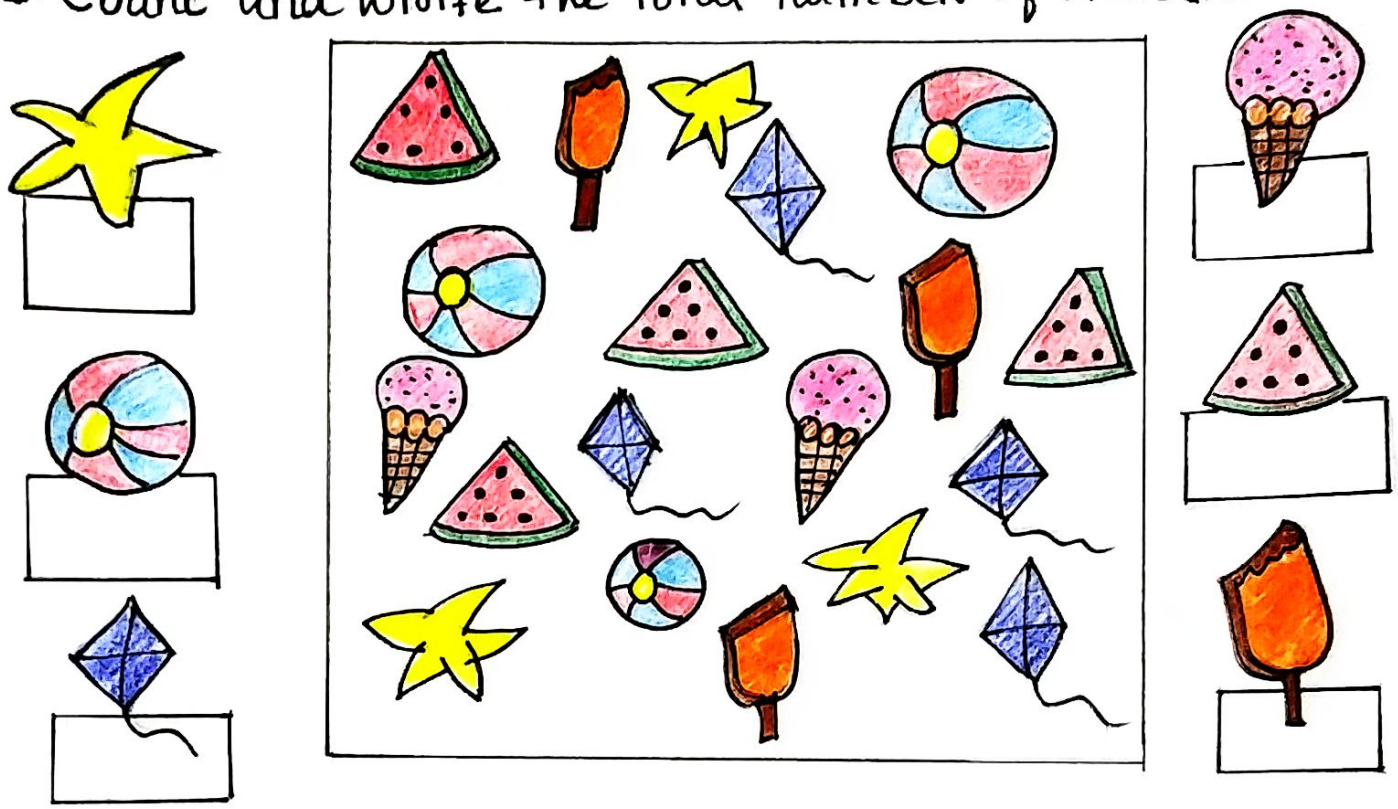

Count and write the total number of item listed below

2.

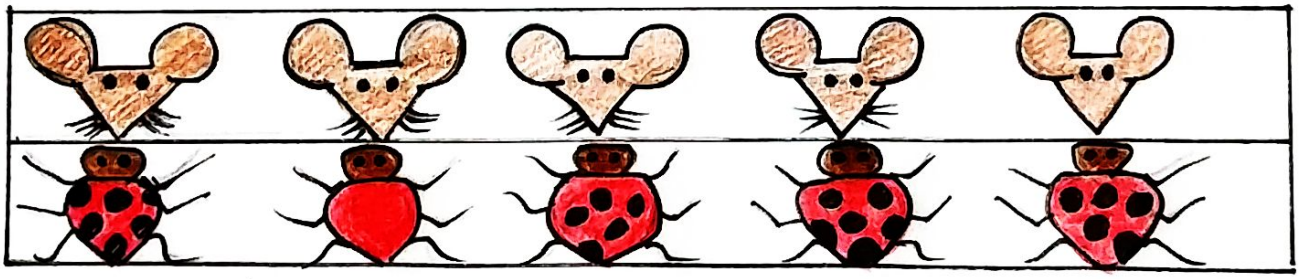

Circle the picture that is different :-

3.

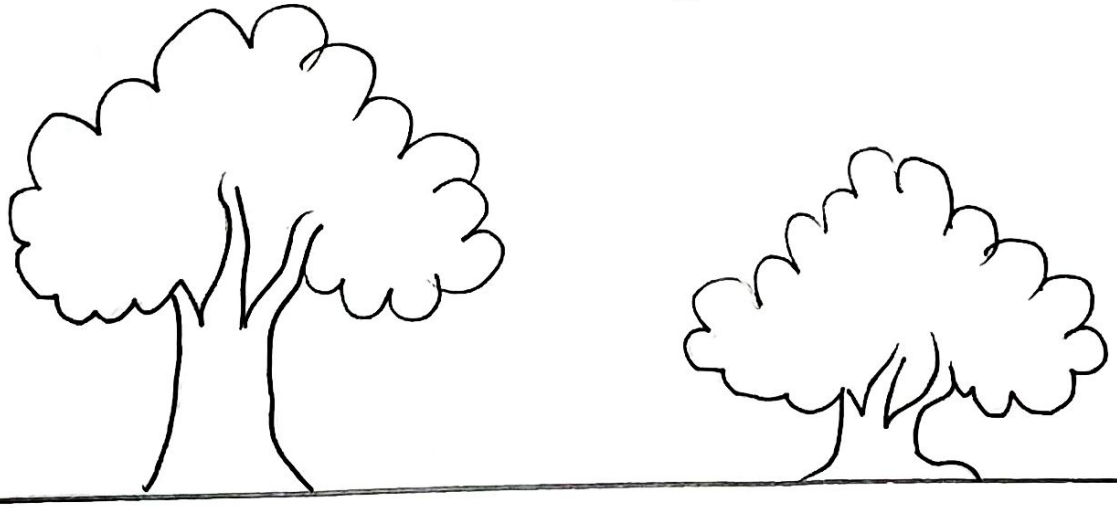

Colour the tallest tree :-