Satish Chandra Memorial School

Mathematics worksheet

Name: .....

Count the pictures and encircle the correct number.

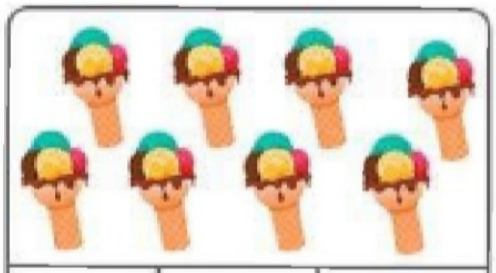

8	9	10

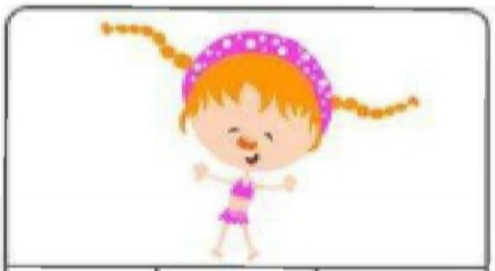

2	3	1

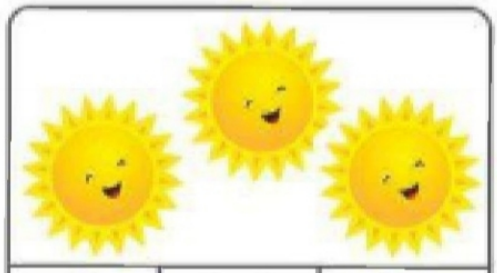

2	7	3

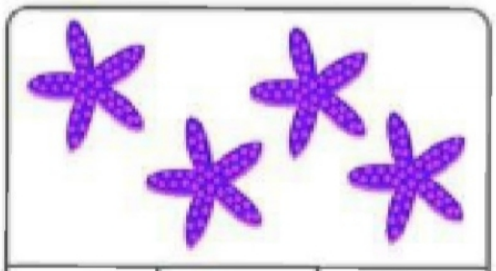

4	3	5

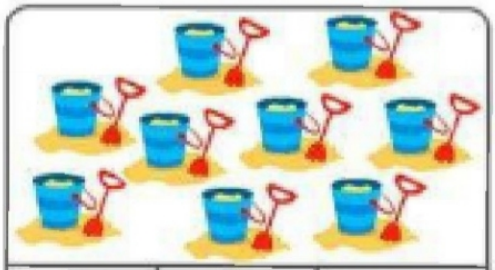

8	7	9

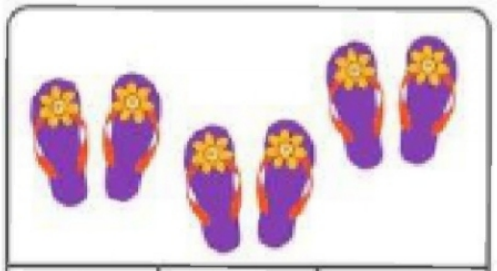

6	8	5