SATISH CHANDRA MEMORIAL SCHOOL

CHAPTER 1 : WHERE TO LOOK FROM

WORK SHEET – 2

1. Is the dotted line on each shape a line of symmetry? write YES or NO

a)

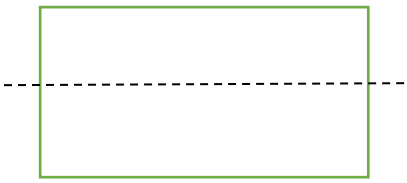

_____

b)

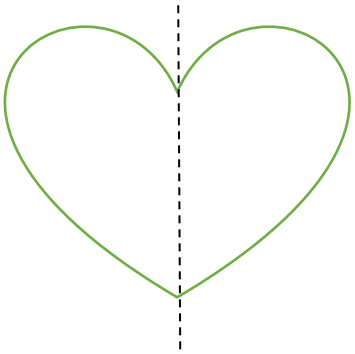

_____

c)

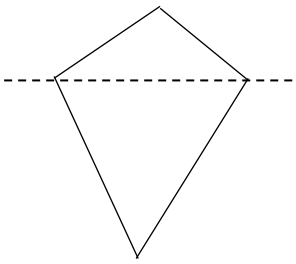

_____

2. Draw the line of symmetry on the following shapes .

a)

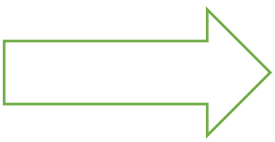

b)

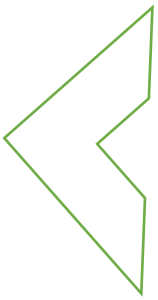

c)

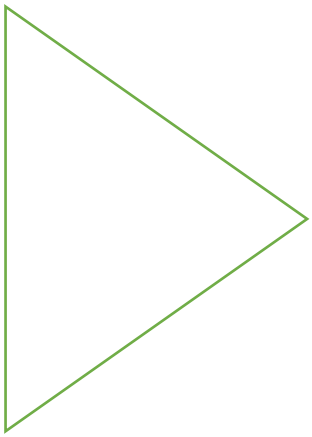

d)

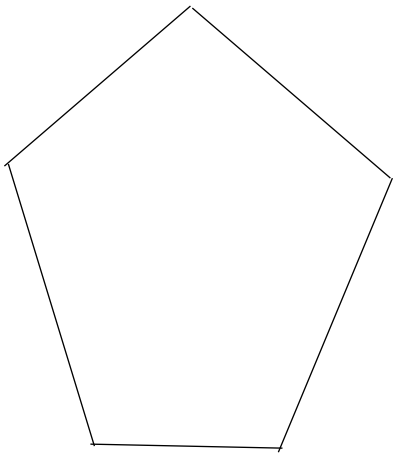

3. Write the type of line symmetry of the following figure

a)

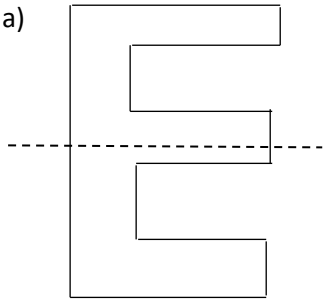

b)

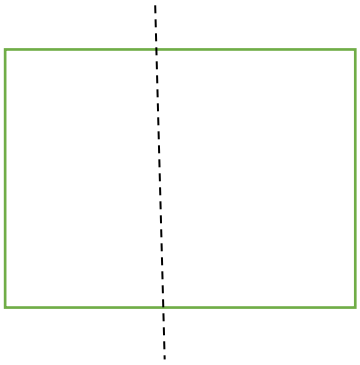

c)

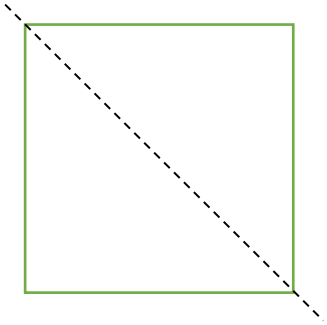

4. How many types of line of symmetry are there ?

a) 2 b) 4 c) 3

5. An imaginary line which divides a figure in to two equal halves is called _____